Lesson 1

Objective: Understand *equal groups of* as multiplication.

Suggested Lesson Structure

Fluency Practice	(5 minutes)
Application Problem	(10 minutes)
Concept Development	(35 minutes)
Student Debrief	(10 minutes)
Total Time	**(60 minutes)**

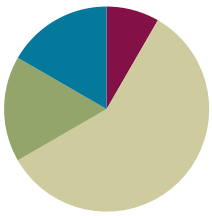

Fluency Practice (5 minutes)

- Group Counting **3.OA.1** (5 minutes)

Group Counting (5 minutes)

Note: Basic skip-counting skills from Grade 2 shift focus in this Grade 3 activity. Group counting lays a foundation for interpreting multiplication as repeated addition. When students count groups in this activity, they add and subtract groups of 2 when counting up and down.

T: Let's count to 20 forward and backward. Watch my fingers to know whether to count up or down. A closed hand means stop. (Show signals as you explain.)

T: (Rhythmically point up until a change is desired. Show a closed hand, then point down.)

S: 1, 2, 3, 4, 5, 6, 7, 8, 9, 10, 11, 12, 13, 14, 15, 16, 17, 18, 19, 20, 19, 18, 17, 16, 15, 14, 13, 12, 11, 10, 9, 8, 7, 6, 5, 4, 3, 2, 1, 0.

T: Let's count to 20 forward and backward again. This time whisper every other number. Say the other numbers in a regular voice.

S: (Whisper) 1, (speak) 2, (whisper) 3, (speak) 4, (whisper) 5, (speak) 6, etc.

T: Let's count to 20 forward and backward again. This time, hum every other number instead of whispering. As you hum, think of the number.

S: (Hum), 2, (hum), 4, (hum), 6, etc.

T: Let's count to 20 forward and backward again. This time, think every other number instead of humming.

S: (Think), 2, (think), 4, (think), 6, etc.

T: What did we just count by? Turn and talk to your partner.

NOTES ON FLUENCY PRACTICE:

Think of fluency as having three goals:

1. Maintenance (staying sharp on previously learned skills).
2. Preparation (targeted practice for the current lesson).
3. Anticipation (skills that ensure that students will be ready for the in-depth work of upcoming lessons).

© 2014 Common Core, Inc. Some rights reserved. commoncore.org
This work is licensed under a Creative Commons Attribution-NonCommercial-ShareAlike 3.0 Unported License.

S: Twos.

T: Let's count by twos. (Direct students to count forward to and backward from 20, changing directions at times.)

Application Problem (10 minutes)

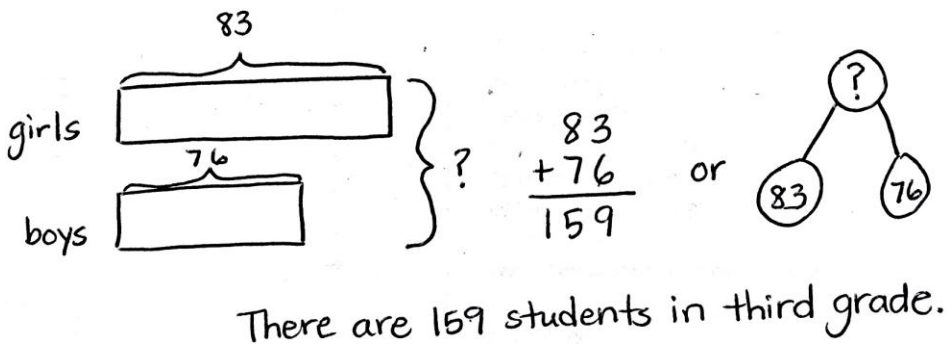

There are 83 girls and 76 boys in the third grade. How many total students are in the third grade?

Note: Students may choose to use a tape diagram or a number bond to model the problem. They are also likely to solve today's Application Problem in less than 10 minutes. Ten minutes have been allotted in order for you to review the RDW (Read, Draw, Write) procedure for problem solving.

Directions on the Read, Draw, Write (RDW) process: Read the problem, draw and label, write an equation, and write a word sentence. The more students participate in reasoning through problems with a systematic approach, the more they internalize those behaviors and thought processes.

(Excerpted from "How to Implement *A Story of Units*." A more complete explanation can also be found in the Grade 3 Module 1 Overview.)

Concept Development (35 minutes)

Materials: (S) 12 counters, personal white board

Problem 1: Skip-count to find the total number of objects.

T: (Select 10 students to come to the front.) At the signal, say how many arms you each have. (Signal.)

S: 2 arms!

T: Since we each represent a group of 2 arms, let's skip-count our volunteers by twos to find how many arms they have all together. To keep track of our count, the students will raise up their arms when we count them.

S: (Count 2, 4, 6, …20.)

T: How many raised arms do we have in all?

S: 20.

© 2014 Common Core, Inc. Some rights reserved. commoncore.org
This work is licensed under a Creative Commons Attribution-NonCommercial-ShareAlike 3.0 Unported License.

T: Arms down. How many twos did we count to find the total? Turn and whisper to your partner.

S: 10 twos.

T: What did you count to find the number of twos?

S: I counted the number of volunteers because each person has a group of two arms.

T: Skip-count to find the total number of arms.

S: (Say 2, 4, 6, ….)

T: (As they count, write 2 + 2 + 2….)

T: Look at our addition sentence. Show thumbs up if you see the correct number of twos.

S: (Show thumbs up.)

T: (Under the addition sentence, write 10 twos.) Clap 3 times if you agree that 10 groups of two is 20.

S: (Clap 3 times.)

T: (Write *10 groups of two is 20* under the other number sentences.)

Sample teacher board:

2 + 2 + 2 + 2 + 2 + 2 + 2 + 2 + 2 + 2 = 20
10 twos
10 groups of two is 20.

Problem 2: Understand the relationship between repeated addition, counting groups in unit form, and multiplication sentences.

Seat students at tables with personal white boards and 12 counters each.

T: You have 12 counters. Use your counters to make **equal groups** of two. How many counters will you put in each group? Show with your fingers.

S: (Hold up 2 fingers and make groups of two.)

T: How many equal groups of two did you make? Tell at the signal. (Signal.)

S: 6 groups.

T: 6 equal groups of how many counters?

S: 6 equal groups of 2 counters.

T: 6 equal groups of 2 counters equal how many counters all together?

S: 12 counters.

T: Write an addition sentence to show your groups on your personal white board.

S: (Write 2 + 2 + 2 + 2 + 2 + 2 = 12.)

T: (Record the addition sentence on the board.) In unit form, how many twos did we add to make 12?

S: 6 twos.

T: (Record 6 twos = 12 under the addition sentence.) 6 × 2 is another way to write 2 + 2 + 2 + 2 + 2 + 2 or 6 twos. (Record 6 × 2 = 12 under 6 twos = 12 on the board.) These number sentences are all saying the same thing.

Sample teacher board:

2 + 2 + 2 + 2 + 2 + 2 = 12
6 twos = 12
6 x 2 = 12

T: Turn and talk to your partner. How do you think 6 × 2 = 12 relates to the other number sentences?

© 2014 Common Core, Inc. Some rights reserved. commoncore.org
This work is licensed under a Creative Commons Attribution-NonCommercial-ShareAlike 3.0 Unported License.

S: They all have twos in them, and the answer is 12. → I think the 6 shows how many twos there are. → You have to count two 6 times because there are 6 groups of them. That's how you get 6 times 2. → 6 × 2 might be an easier way to write a long addition sentence.

T: Ways that are easier and faster are efficient. When we have equal groups, **multiplication** is a more efficient way to find the total than repeated addition.

Repeat the process with 4 threes, 3 fours, and 2 sixes to get students comfortable with the relationship between repeated addition, counting groups in unit form, and multiplication sentences.

NOTES ON MULTIPLE MEANS OF REPRESENTATION:

It may be necessary to explicitly connect *times* and the symbol ×. Have students analyze the model. "How many times do you see a group of two?" Have them count the groups, write the number sentence, and say the words together.

- 6 groups of two equal 12.
- 6 times 2 equals 12.

Problem 3:

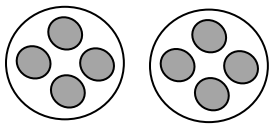

Write multiplication sentences from equal groups.

Draw or project the picture to the right.

T: These are equal groups. Turn and tell your partner why they are equal.

S: There are the same number of grey circles in each group. → All of the grey circles are the same size and shape, and there are 4 in each group.

T: Work with your partner to write a repeated addition and a multiplication sentence for this picture.

S: (Write 4 + 4 = 8 and either 2 × 4 = 8 or 4 × 2 = 8.)

MP.3

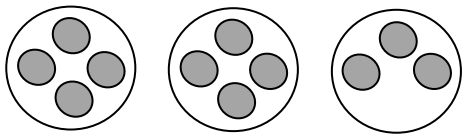

T: (Project or draw the following image.) Look at my new drawing and the multiplication sentence I wrote to represent it. Check my work by writing an addition sentence and counting to find the total number of objects.

3 × 4 = 12

NOTES ON MULTIPLE MEANS OF ACTION AND EXPRESSION:

Some students may need more scaffolding to realize that multiplication cannot be used to find totals with groups that are not equal. Use the following questions to scaffold.

- Does the drawing show 3 fours?
- Does 3 times 4 represent this drawing?
- How might we redraw the picture to make it show 3 × 4?

S: (Write 4 + 4 + 3 = 11.)

T: Use your addition sentence as you talk to your partner about why you agree or disagree with my work.

S: I disagree because my addition sentence equals 11, not 12. → It's because that last group doesn't have 4 circles. → You can do multiplication when the groups are equal. → Here, the groups aren't equal, so the drawing doesn't show 3 × 4.

T: I hear most students disagreeing because my groups are not equal. True, to **multiply** you must have equal groups.

© 2014 Common Core, Inc. Some rights reserved. commoncore.org
This work is licensed under a Creative Commons Attribution-NonCommercial-ShareAlike 3.0 Unported License.

Problem Set (10 minutes)

Students should do their personal best to complete the Problem Set within the allotted 10 minutes. Some problems do not specify a method for solving. This is an intentional reduction of scaffolding that invokes MP.5, Use Appropriate Tools Strategically. Students should solve these problems using the RDW approach used for Application Problems.

For some classes, it may be appropriate to modify the assignment by specifying which problems students should work on first. With this option, let the careful sequencing of the Problem Set guide your selections so that problems continue to be scaffolded. Balance word problems with other problem types to ensure a range of practice. Assign incomplete problems for homework or at another time during the day.

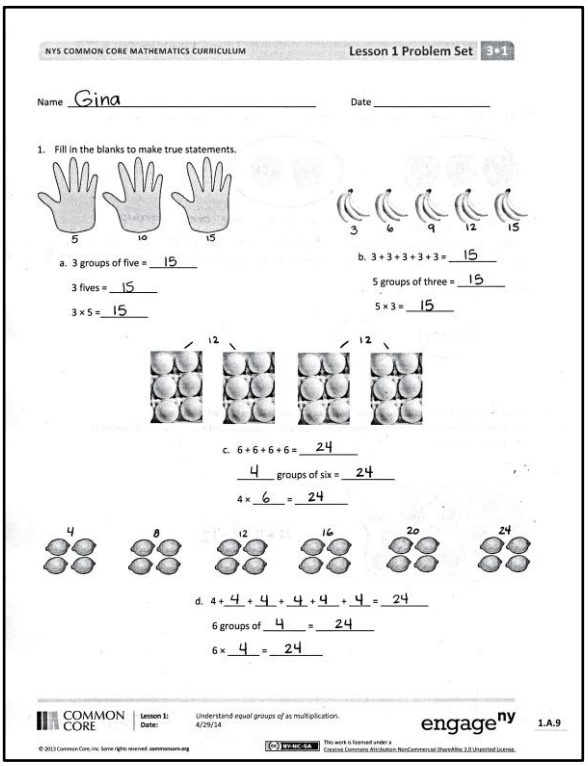

NYS COMMON CORE MATHEMATICS CURRICULUM Lesson 1 Problem Set 3•1

Name Gina Date

1. Fill in the blanks to make true statements.

a. 3 groups of five = 15
3 fives = 15
3 × 5 = 15

b. 3 + 3 + 3 + 3 + 3 = 15
5 groups of three = 15
5 × 3 = 15

c. 6 + 6 + 6 + 6 = 24
4 groups of six = 24
4 × 6 = 24

d. 4 + 4 + 4 + 4 + 4 + 4 = 24
6 groups of 4 = 24
6 × 4 = 24

COMMON CORE Lesson 1: Understand *equal groups of* as multiplication. Date: 4/29/14 engage^ny 1.A.9

© 2013 Common Core, Inc. Some rights reserved. commoncore.org This work is licensed under a Creative Commons Attribution-NonCommercial-ShareAlike 3.0 Unported License.

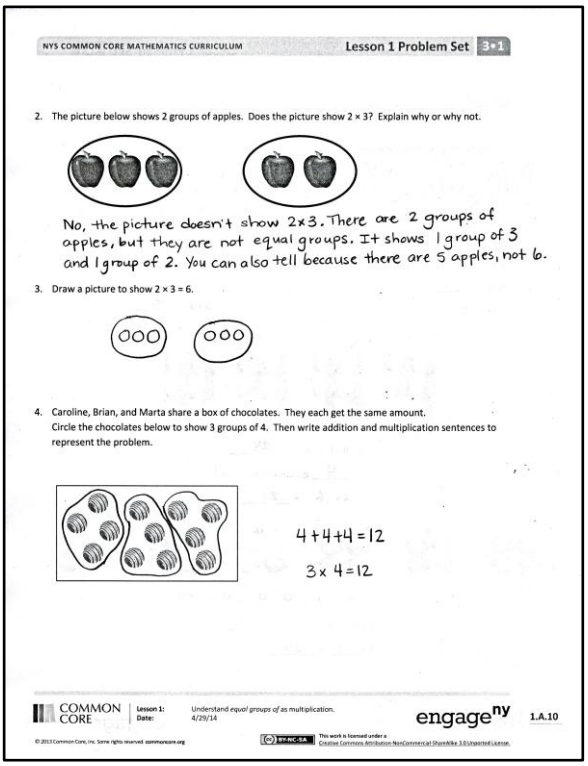

NYS COMMON CORE MATHEMATICS CURRICULUM Lesson 1 Problem Set 3•1

2. The picture below shows 2 groups of apples. Does the picture show 2 × 3? Explain why or why not.

No, the picture doesn't show 2×3. There are 2 groups of apples, but they are not equal groups. It shows 1 group of 3 and 1 group of 2. You can also tell because there are 5 apples, not 6.

3. Draw a picture to show 2 × 3 = 6.

4. Caroline, Brian, and Marta share a box of chocolates. They each get the same amount. Circle the chocolates below to show 3 groups of 4. Then write addition and multiplication sentences to represent the problem.

4 + 4 + 4 = 12
3 × 4 = 12

COMMON CORE Lesson 1: Understand *equal groups of* as multiplication. Date: 4/29/14 engage^ny 1.A.10

© 2013 Common Core, Inc. Some rights reserved. commoncore.org This work is licensed under a Creative Commons Attribution-NonCommercial-ShareAlike 3.0 Unported License.

Student Debrief (10 minutes)

Lesson Objective: Understand *equal groups of* as multiplication.

The Student Debrief is intended to invite reflection and active processing of the total lesson experience.

Invite students to review their solutions for the Problem Set. They should check work by comparing answers with a partner before going over answers as a class. Look for misconceptions or misunderstandings that can be addressed in the Debrief. Guide students in a conversation to debrief the Problem Set and process the lesson.

You may choose to use any combination of the questions below to lead the discussion.

- On the first page, what did you notice about the answers to your problems?
- Discuss the relationship between repeated addition and the unit form *2 groups of three* or *3 groups of two,* depending on the drawing.
- Discuss the relationship between repeated addition, unit form, and the multiplication sentence 3 × 2 = 6.
- Review the new vocabulary presented in the lesson: **equal groups**, **multiplication**, and **multiply**.

© 2014 Common Core, Inc. Some rights reserved. commoncore.org This work is licensed under a Creative Commons Attribution-NonCommercial-ShareAlike 3.0 Unported License.

Exit Ticket (3 minutes)

After the Student Debrief, instruct students to complete the Exit Ticket. A review of their work will help you assess the students' understanding of the concepts that were presented in the lesson today and plan more effectively for future lessons. You may read the questions aloud to the students.

© 2014 Common Core, Inc. Some rights reserved. commoncore.org
This work is licensed under a Creative Commons Attribution-NonCommercial-ShareAlike 3.0 Unported License.

Name _____ Date _____

1.

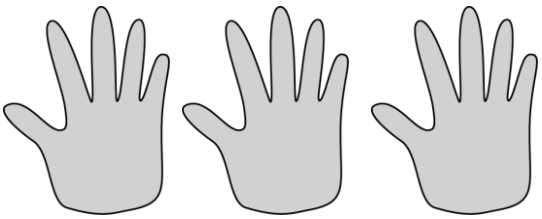

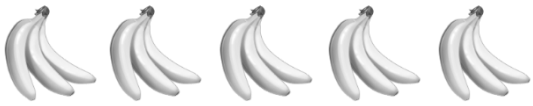

Fill in the blanks to make true statements.

a. 3 groups of five = _____

3 fives = _____

3 × 5 = _____

b. 3 + 3 + 3 + 3 + 3 = _____

5 groups of three = _____

5 × 3 = _____

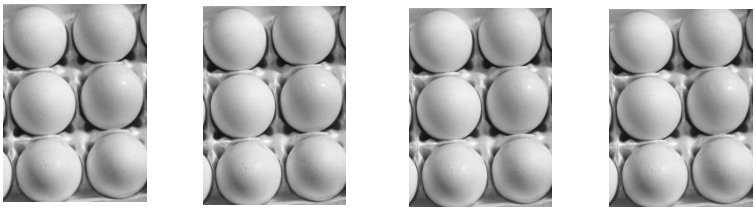

c. 6 + 6 + 6 + 6 = _____

_____ groups of six = _____

4 × _____ = _____

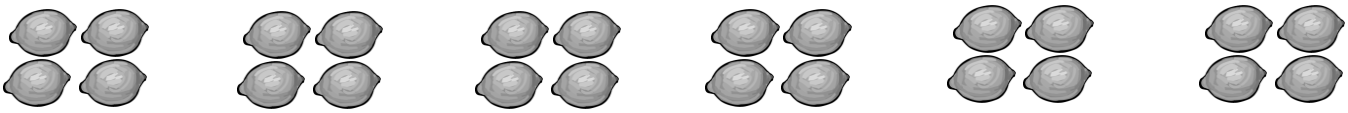

d. 4 +____ + ____ + ____ + ____ + ____ = _____

6 groups of _____ = _____

6 × _____ = _____

© 2014 Common Core, Inc. Some rights reserved. commoncore.org
This work is licensed under a Creative Commons Attribution-NonCommercial-ShareAlike 3.0 Unported License.

2.

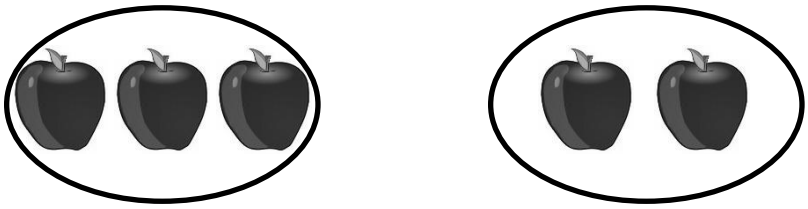

The picture below shows 2 groups of apples. Does the picture show 2 × 3? Explain why or why not.

3. Draw a picture to show 2 × 3 = 6.

4.

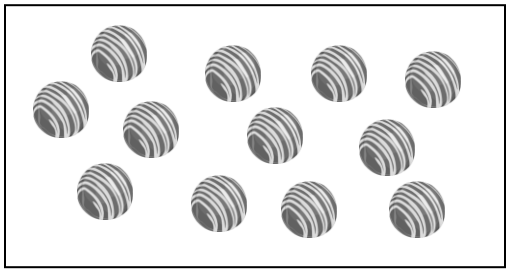

Caroline, Brian, and Marta share a box of chocolates. They each get the same amount. Circle the chocolates below to show 3 groups of 4. Then, write a repeated addition and a multiplication sentence to represent the picture.

© 2014 Common Core, Inc. Some rights reserved. commoncore.org
This work is licensed under a Creative Commons Attribution-NonCommercial-ShareAlike 3.0 Unported License.

Name _____ Date _____

1.

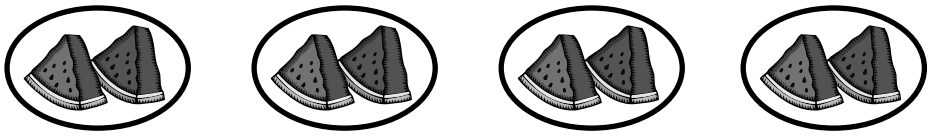

The picture below shows 4 groups of 2 slices of watermelon. Fill in the blanks to make true repeated addition and multiplication sentences that represent the picture.

2 + ____ + ____ + ____ = _____

4 × _____ = _____

2. Draw a picture to show 3 + 3 + 3 = 9. Then, write a multiplication sentence to represent the picture.

© 2014 Common Core, Inc. Some rights reserved. commoncore.org
This work is licensed under a Creative Commons Attribution-NonCommercial-ShareAlike 3.0 Unported License.

Name _____ Date _____

1.

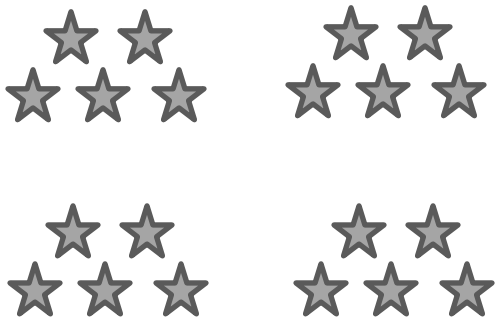

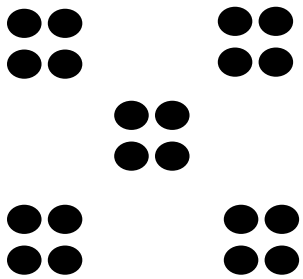

Fill in the blanks to make true statements.

a. 4 groups of five = _____

4 fives = _____

4 × 5 = _____

b. 5 groups of four = _____

5 fours = _____

5 × 4 = _____

c.

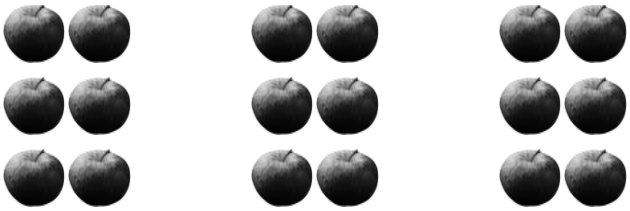

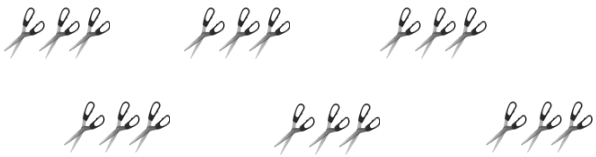

6 + 6 + 6 = _____

_____ groups of six = _____

3 × _____ = _____

d. 3 + ____ + ____ + ____ + ____ + ____ = _____

6 groups of _____ = _____

6 × _____ = _____

© 2014 Common Core, Inc. Some rights reserved. commoncore.org
This work is licensed under a Creative Commons Attribution-NonCommercial-ShareAlike 3.0 Unported License.

2.

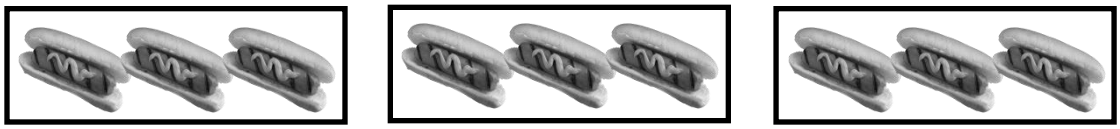

The picture below shows 3 groups of hot dogs. Does the picture show 3 × 3? Explain why or why not.

3. Draw a picture to show 4 × 2 = 8.

4.

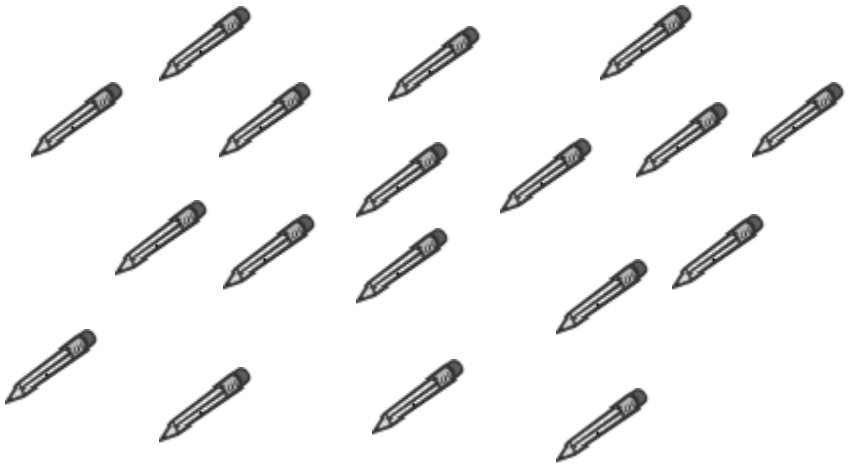

Circle the pencils below to show 3 groups of 6. Write a repeated addition and a multiplication sentence to represent the picture.

© 2014 Common Core, Inc. Some rights reserved. commoncore.org
This work is licensed under a Creative Commons Attribution-NonCommercial-ShareAlike 3.0 Unported License.