Lesson 5: Events and Venn Diagrams

Student Outcomes

- Students represent events by shading appropriate regions in a Venn diagram.
- Given a chance experiment with equally likely outcomes, students calculate counts and probabilities by adding or subtracting given counts or probabilities.
- Students interpret probabilities in context.

Lesson Notes

This lesson introduces Venn diagrams to represent the sample space and various events and sets the stage for the two lessons that follow, which introduce students to probability formulas. The purpose is to provide a bridge between using the two-way table approach and using formulas to calculate probabilities. Venn diagrams also provide an opportunity to visually represent the population needed to understand what is requested in the exercises.

Classwork

Opening (4 minutes)

While blank Venn diagrams are supplied for most exercises, use the examples to informally assess students. As students become proficient with Venn diagrams, consider asking them to solve without providing the diagrams.

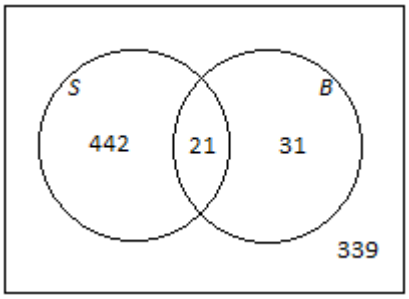

Draw the following Venn diagram on the board:

Discuss the following descriptions of a certain high school:

- 442 students participate in organized sports but do not play in the band,
- 31 students play in the band but do not participate in organized sports,
- 21 students participate in organized sports and play in the band, and
- 339 students neither participate in organized sports nor play in the band.

Indicate to students (especially if this is their first time working with Venn diagrams) that the diagram you drew and the descriptions you gave of a certain high school are

Scaffolding:

For students working above grade level, consider giving the image of the Venn diagram and asking students to describe a situation that could be modeled by this Venn diagram.

For students operating below grade level, consider beginning class by creating a Venn diagram from information about the class. (For example, which students take chemistry, which students take the bus to school, and which students take chemistry and take the bus to school.) Basing the Venn diagram on a concrete situation may increase accessibility.

© 2014 Common Core, Inc. Some rights reserved. commoncore.org
This work is licensed under a Creative Commons Attribution-NonCommercial-ShareAlike 3.0 Unported License.

connected. Ask students what they think the outer rectangle represents. If necessary to continue this discussion, point out that the rectangle is a visual representation of all of the student *population* of the school (emphasize population). Also ask students to explain what they think the circle labeled S represents and what the circle labeled B represents. Allow your students to develop a description of circle S as high school students who participate in sports and circle B as students who play in the band. Ask them to also explain why the circles overlap and what the overlapping part of the circles represents in this school. As students begin to make sense of this diagram with the numbers provided about this high school, ask them the following questions:

MP.1 & MP.2

- How many students participate in organized sports?
  - $442 + 21 = 463$
- How many students play in the band?
  - $31 + 21 = 52$
- How many students do not participate in organized sports?
  - $31 + 339 = 370$
- How many students participate in organized sports <u>or</u> play in the band? (Explain that *or* always includes the possibility of *both*.)
  - $442 + 21 + 31 = 494$

Connecting the numbers in the Venn diagram to probability questions will be a focus of this lesson.

Example 1 (5 minutes): Shading Regions of a Venn Diagram

Here students are introduced to Venn diagrams and are shown the process of shading appropriate regions. Work through each part as a class.

Example 1: Shading Regions of a Venn Diagram

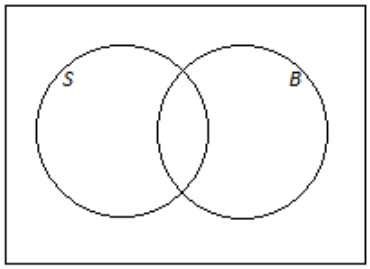

At a high school, some students play soccer and some do not. Also, some students play basketball and some do not. This scenario can be represented by a Venn diagram, as shown below. The circle labeled S represents the students who play soccer, the circle labeled B represents the students who play basketball, and the rectangle represents all the students at the school.

© 2014 Common Core, Inc. Some rights reserved. commoncore.org
This work is licensed under a Creative Commons Attribution-NonCommercial-ShareAlike 3.0 Unported License.

On the Venn diagrams provided, shade the region representing the students who

a.

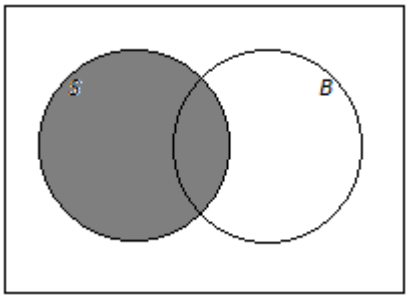

play soccer.

b.

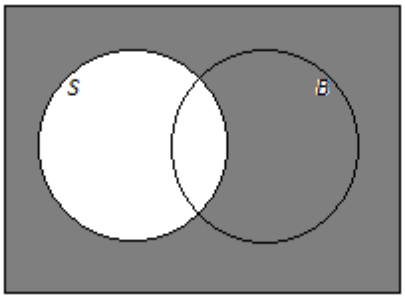

do not play soccer.

c.

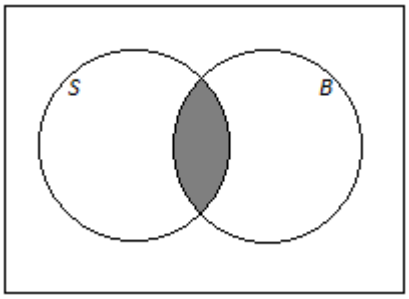

play soccer and basketball.

d.

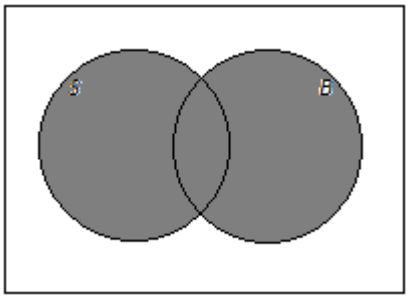

play soccer or basketball.

Exercise 1 (5 minutes)

Let students work individually shading regions of a Venn diagram. Then allow them to compare answers with a neighbor.

Exercise 1

An online bookstore offers a large selection of books. Some of the books are works of fiction, and some are not. Also, some of the books are available as e-books, and some are not. Let F be the set of books that are works of fiction, and let E be the set of books that are available as e-books. On the Venn diagrams provided, shade the regions representing books that are

a.

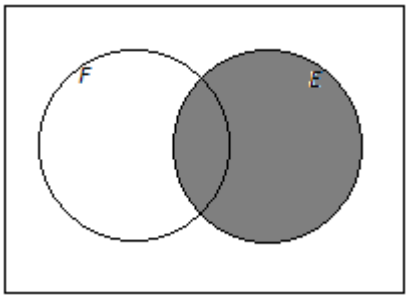

available as e-books.

b.

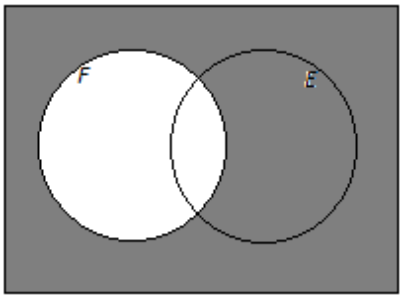

not works of fiction.

© 2014 Common Core, Inc. Some rights reserved. commoncore.org
This work is licensed under a Creative Commons Attribution-NonCommercial-ShareAlike 3.0 Unported License.

c.

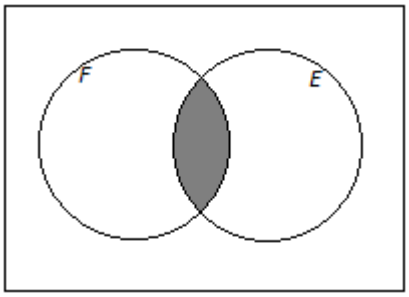

works of fiction and available as e-books.

d.

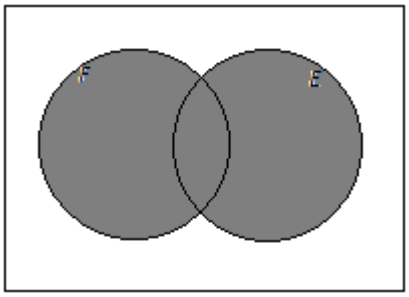

works of fiction or available as e-books.

e.

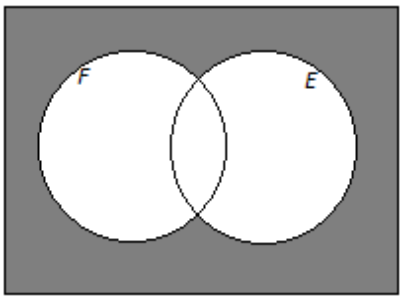

neither works of fiction nor available as e-books.

f.

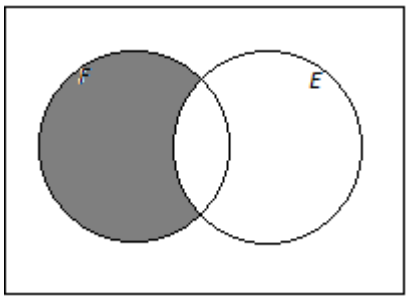

works of fiction that are not available as e-books.

Example 2 (6 minutes): Showing Numbers of Possible Outcomes (and Probabilities) in a Venn Diagram

Students are introduced to the use of Venn diagrams to display numbers of possible outcomes and probabilities and how these numbers or probabilities can be added or subtracted.

Note that the technique of showing the number (or probability) associated with an entire circle in the Venn diagram uses a line drawn to the circle. This is the only way to add this information to the diagram without introducing confusion.

Each of the probabilities in the final part of the question is calculated by dividing the equivalent number in the first Venn diagram by 500. It is important to point out to the students that the four probabilities in the diagram sum to 1, as this fact will be used in the exercises that follow.

Example 2: Showing Numbers of Possible Outcomes (and Probabilities) in a Venn Diagram

Think again about the school introduced in Example 1. Suppose that 230 students play soccer, 190 students play basketball, and 60 students play both sports. There are a total of 500 students at the school.

a.

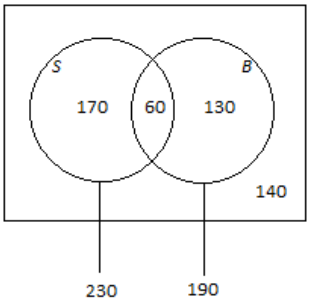

Complete the Venn diagram below by writing the numbers of students in the various regions of the diagram.

Answer:

© 2014 Common Core, Inc. Some rights reserved. commoncore.org
This work is licensed under a Creative Commons Attribution-NonCommercial-ShareAlike 3.0 Unported License.

b. How many students play basketball but not soccer?

$190 - 60 = 130$

c. Suppose that a student will be selected at random from the school.

i. What is the probability that the selected student plays both sports?

$\frac{60}{500} = 0.12$

ii.

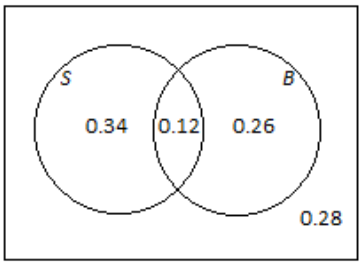

Complete the Venn diagram below by writing the probabilities associated with the various regions of the diagram.

Answer:

Example 3 (8 minutes): Adding and Subtracting Probabilities

Students are introduced to problems where probabilities (not counts) are given and to more challenging additions and subtractions than in Example 2. The proportions are given as percentages in the questions, but the solution should be expressed entirely in terms of decimals.

Part (b) is designed to demonstrate that students are doing the same work as in the previous lessons but expressing it in a different way (Venn diagrams instead of hypothetical 1000 tables). However, the process of transcribing the probabilities from the Venn diagram to the table is a relatively straightforward one; so, you can omit this part of the question if you feel you might be short of time. Nonetheless, it is important that students be aware that both approaches are valid and ultimately lead to the same answer.

Example 3: Adding and Subtracting Probabilities

Think again about the online bookstore introduced in Exercise 1, and suppose that 62% of the books are works of fiction, 47% are available as e-books, and 14% are available as e-books but are not works of fiction. A book will be selected at random.

a.

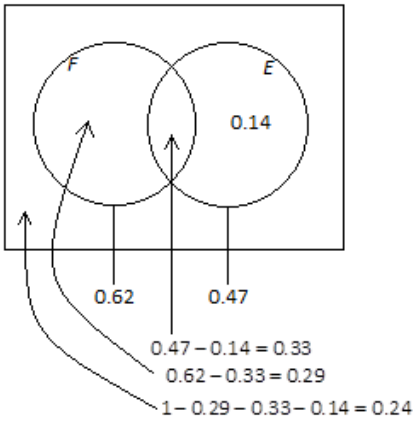

Using a Venn diagram, find the probability that the book will be

i. a work of fiction and available as an e-book.

$P(F \text{ and } E) = 0.33$

ii. neither a work of fiction nor available as an e-book.

$P(\text{neither } F \text{ nor } E) = 0.24$

© 2014 Common Core, Inc. Some rights reserved. commoncore.org
This work is licensed under a Creative Commons Attribution-NonCommercial-ShareAlike 3.0 Unported License.

Scaffolding:

Consider asking students to generate their own table rather than completing one that is already constructed.

b. Return to the information given at the beginning of the question: 62% of the books are works of fiction, 47% are available as e-books, and 14% are available as e-books but are not works of fiction.

i. How would this information be shown in a hypothetical 1000 table? (Show your answers in the table provided below.)

	Fiction	Not Fiction	Total
Available as E-Book	330	140	470
Not Available as E-Book	290	240	530
Total	620	380	$1,000$

ii. Complete the hypothetical 1000 table given above.

iii. Complete the table below showing the probabilities of the events represented by the cells in the table.

	Fiction	Not Fiction	Total
Available as E-Book	0.33	0.14	0.47
Not available as E-Book	0.29	0.24	0.53
Total	0.62	0.38	1

iv. How do the probabilities in your table relate to the probabilities you calculated in part (a)?

The probabilities are the same.

Exercise 2 (5 minutes)

MP.2

Students practice the approaches introduced in the preceding examples. In this exercise, students are given an opportunity to reason abstractly and quantitatively by using a Venn diagram to represent the given information and answering questions about probability.

Let students work with a partner and confirm answers as a class. In this exercise, you could permit students to omit part (c) if you feel they might be short of time.

Exercise 2

When a fish is selected at random from a tank, the probability that it has a green tail is 0.64, the probability that it has red fins is 0.25, and the probability that it has both a green tail and red fins is 0.19.

a.

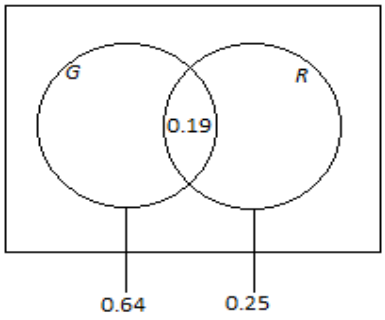

Draw a Venn diagram to represent this information.

© 2014 Common Core, Inc. Some rights reserved. commoncore.org
This work is licensed under a Creative Commons Attribution-NonCommercial-ShareAlike 3.0 Unported License.

b. Find the probability that the fish has

i. red fins but does not have a green tail.

$0.25 - 0.19 = 0.06$

ii. a green tail but not red fins.

$0.64 - 0.19 = 0.45$

iii. neither a green tail nor red fins.

$1 - 0.45 - 0.19 - 0.06 = 0.30$

c. Complete the table below showing the probabilities of the events corresponding to the cells of the table.

	Green tail	Not green tail	Total
Red Fins	0.19	0.06	0.25
Not Red Fins	0.45	0.30	0.75
Total	0.64	0.36	1.00

Exercise 3 (5 minutes)

This exercise is slightly more challenging and provides additional practice with the process of adding and subtracting probabilities using a Venn diagram. The proportions are given in the question as percentages, but the solution should be expressed entirely in terms of decimals, as probabilities are typically expressed on a scale from 0 to 1.

Let students continue to work with a partner and then confirm the answer as a class.

Exercise 3

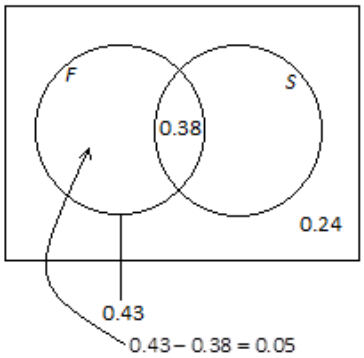

In a company, 43% of the employees have access to a fax machine, 38% have access to a fax machine and a scanner, and 24% have access to neither a fax machine nor a scanner. Suppose that an employee will be selected at random. Using a Venn diagram, calculate the probability that the randomly selected employee will not have access to a scanner. (Note that Venn diagrams and probabilities use decimals or fractions, not percentages.) Explain how you used the Venn diagram to determine your answer.

$$P(not\ S) = 0.05 + 0.24 = 0.29$$

I can see from the Venn diagram that 5% of the employees have access to a fax machine but not a scanner, and 24% don't have access to either. So, I combined the two to find the probability that a randomly selected employee will not have access to a scanner.

© 2014 Common Core, Inc. Some rights reserved. commoncore.org
This work is licensed under a Creative Commons Attribution-NonCommercial-ShareAlike 3.0 Unported License.

Closing (2 minutes)

If time allows, consider introducing the mathematical symbols for "and," "or," and "not." This terminology and the notation for intersections, unions, and complements are introduced in Problem 4 of the Problem Set, but if you have time, consider doing this problem in class.

- The *intersection* of the set A and the set B is written as $A \cap B$ and is read as A intersect B. It consists of the elements that are in both A and B.
- The *union* of the set A and the set B is written as $A \cup B$ and is read as A union B. It consists of the elements that are in either A or B or both.
- The *complement* of the set A is written as A^C and is read as A complement. It consists of the elements that are not in A. Other common notations for the A complement are A' and $\bar{A}$.

Note that it may be useful for students to have access to these symbols in a graphic organizer or as a visual on a poster. This should include the symbol, what it is called, and what it means.

Ask students to summarize the main ideas of the lesson in writing or with a neighbor. Use this as an opportunity to informally assess comprehension of the lesson. The Lesson Summary below offers some important concepts that should be included.

Lesson Summary

In a probability experiment, the events can be represented by circles in a Venn diagram.

Combinations of events using "and," "or," and "not" can be shown by shading the appropriate regions of the Venn diagram.

The number of possible outcomes can be shown in each region of the Venn diagram; alternatively, probabilities may be shown. The number of outcomes in a given region (or the probability associated with it) can be calculated by adding or subtracting the known numbers of possible outcomes (or probabilities).

Exit Ticket (5 minutes)

© 2014 Common Core, Inc. Some rights reserved. commoncore.org
This work is licensed under a Creative Commons Attribution-NonCommercial-ShareAlike 3.0 Unported License.

Name _____ Date _____

Lesson 5: Events and Venn Diagrams

Exit Ticket

1. At a high school, some students take Spanish and some do not. Also, some students take an arts subject, and some do not. Let S be the set of students who take Spanish and A be the set of students who take an arts subject. On the Venn diagrams given, shade the region representing the students who

a.

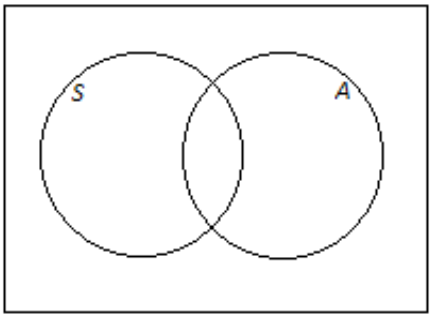

take Spanish and an arts subject.

b.

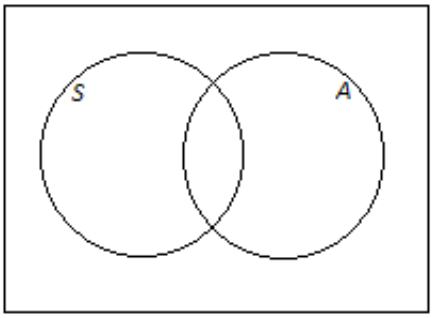

take Spanish or an arts subject.

c.

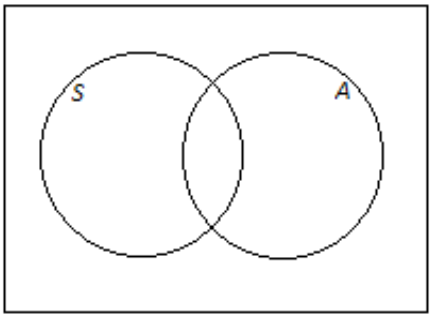

take Spanish but do not take an arts subject.

d.

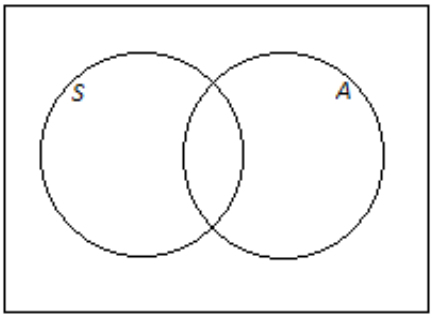

do not take an arts subject.

© 2014 Common Core, Inc. Some rights reserved. commoncore.org
This work is licensed under a Creative Commons Attribution-NonCommercial-ShareAlike 3.0 Unported License.

2.

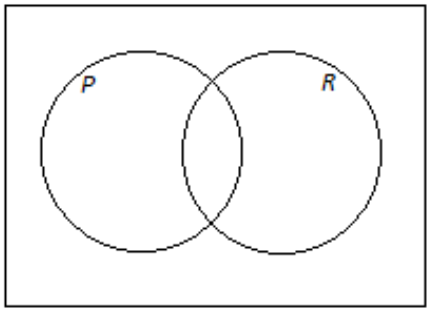

When a player is selected at random from a high school boys' baseball team, the probability that he is a pitcher is 0.35, the probability that he is right-handed is 0.79, and the probability that he is a right-handed pitcher is 0.26. Let P be the event that a player is a pitcher, and let R be the event that a player is right-handed. A Venn diagram is provided below.

Use the Venn diagram to calculate the probability that a randomly selected player is each of the following. Explain how you used the Venn diagram to determine your answer.

a. right-handed but not a pitcher

b. a pitcher but not right-handed

c. neither right-handed nor a pitcher

© 2014 Common Core, Inc. Some rights reserved. commoncore.org
This work is licensed under a Creative Commons Attribution-NonCommercial-ShareAlike 3.0 Unported License.

Exit Ticket Sample Solutions

1. At a high school, some students take Spanish and some do not. Also, some students take an arts subject, and some do not. Let S be the set of students who take Spanish and A be the set of students who take an arts subject. On the Venn diagrams given, shade the region representing the students who

   a.

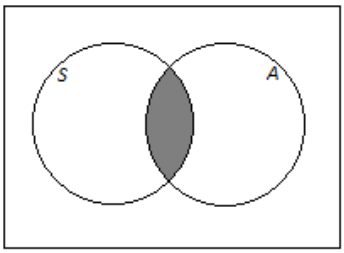

take Spanish and an arts subject.

   b.

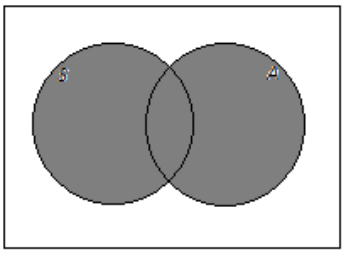

take Spanish or an arts subject.

   c.

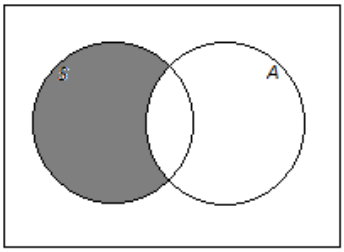

take Spanish but do not take an arts subject.

   d.

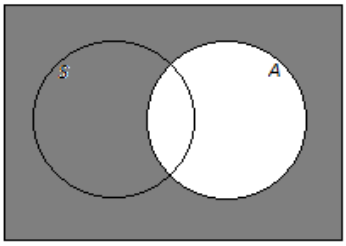

do not take an arts subject.

2.

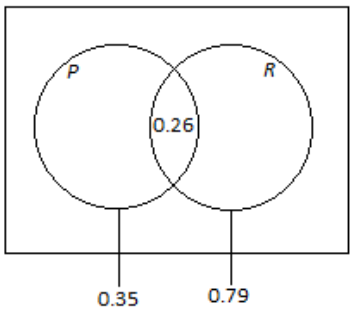

When a player is selected at random from a high school boys' baseball team, the probability that he is a pitcher is 0.35, the probability that he is right-handed is 0.79, and the probability that he is a right-handed pitcher is 0.26. Let P be the event that a player is a pitcher, and let R be the event that a player is right-handed. A Venn diagram is provided below.

Use the Venn diagram to calculate the probability that a randomly selected player is each of the following. Explain how you used the Venn diagram to determine your answer.

   a. right-handed but not a pitcher

   $0.79 - 0.26 = 0.53$

   I found the probability that the player was right-handed (0.79) and subtracted the probability that the player was also a pitcher (0.26).

© 2014 Common Core, Inc. Some rights reserved. commoncore.org
This work is licensed under a Creative Commons Attribution-NonCommercial-ShareAlike 3.0 Unported License.

b. a pitcher but not right-handed

$0.35 - 0.26 = 0.09$

I found the probability that the player was a pitcher (0.35) and subtracted the probability that the player was also right-handed (0.26).

c. neither right-handed nor a pitcher

$1 - 0.09 - 0.26 - 0.53 = 0.12$

I used the Venn diagram to determine all of the probabilities associated with the player being right-handed and/or a pitcher. Then I subtracted each from 1 to find the probability that the player was not either.

Problem Set Sample Solutions

1. On a flight, some of the passengers have frequent flier status and some do not. Also, some of the passengers have checked baggage and some do not. Let the set of passengers who have frequent flier status be F and the set of passengers who have checked baggage be C. On the Venn diagrams provided, shade the regions representing passengers who

a.

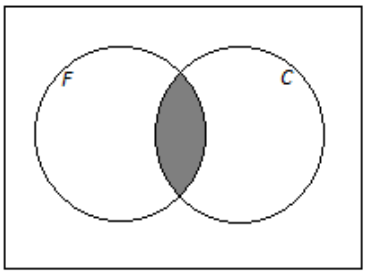

have frequent flier status and have checked baggage.

b.

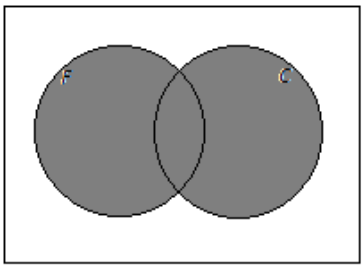

have frequent flier status or have checked baggage.

c.

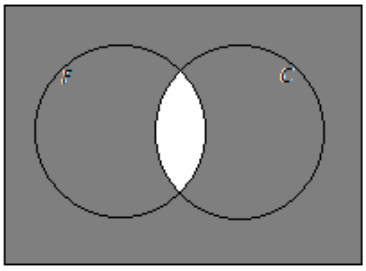

do not have both frequent flier status and checked baggage.

d.

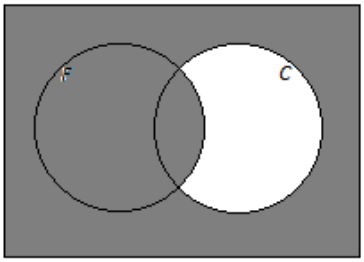

have frequent flier status or do not have checked baggage.

© 2014 Common Core, Inc. Some rights reserved. commoncore.org
This work is licensed under a Creative Commons Attribution-NonCommercial-ShareAlike 3.0 Unported License.

2. For the scenario introduced in Problem 1, suppose that, of the 400 people on the flight, 368 have checked baggage, 228 have checked baggage but do not have frequent flier status, and 8 have neither frequent flier status nor checked baggage.

   a.

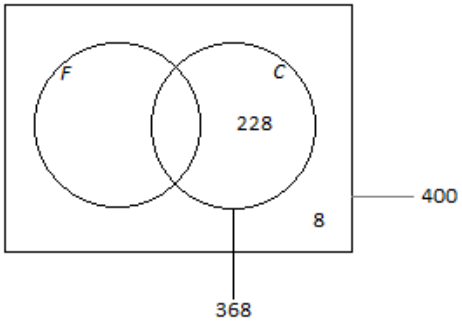

Using a Venn diagram, calculate the number of people on the flight who

      i. have frequent flier status and have checked baggage.

      The number of passengers with frequent flier status and checked baggage is $368 - 228 = 140$.

      ii. have frequent flier status.

      The number of passengers with frequent flier status is $400 - 8 - 228 = 164$.

   b.

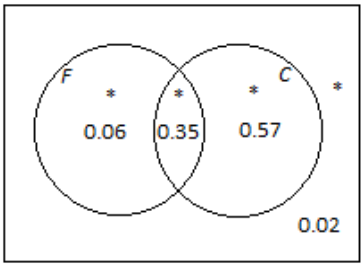

In the Venn diagram provided below, write the probabilities of the events associated with the regions marked with a star (*).

      Answer:

3. When an animal is selected at random from those at a zoo, the probability that it is North American (meaning that its natural habitat is in the North American continent) is 0.65, the probability that it is both North American and a carnivore is 0.16, and the probability that it is neither American nor a carnivore is 0.17.

   a.

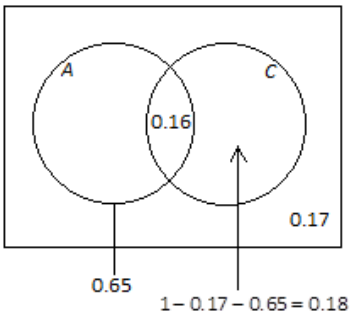

Using a Venn diagram, calculate the probability that a randomly selected animal is a carnivore.

$$P(C) = 0.16 + 0.18 = 0.34$$

   b. Complete the table below showing the probabilities of the events corresponding to the cells of the table.

	American	Not American	Total
Carnivore	0.16	0.18	0.34
Not carnivore	0.49	0.17	0.66
Total	0.65	0.35	1.00

© 2014 Common Core, Inc. Some rights reserved. commoncore.org
This work is licensed under a Creative Commons Attribution-NonCommercial-ShareAlike 3.0 Unported License.

4. This question introduces the mathematical symbols for "and," "or," and "not."

Considering all the people in the world, let A be the set of Americans (citizens of the United States), and let B be the set of people who have brothers.

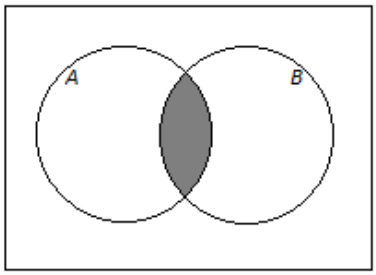

- The set of people who are Americans and have brothers is represented by the shaded region in the Venn diagram below.

This set is written $A \cap B$ (read "A intersect B"), and the probability that a randomly selected person is American and has a brother is written $P(A \cap B)$.

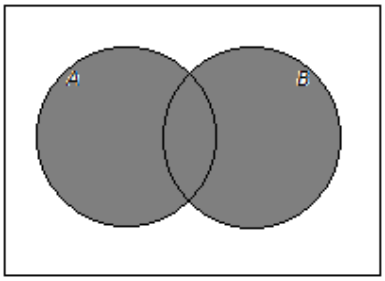

- The set of people who are Americans or have brothers is represented by the shaded region in the Venn diagram below.

This set is written $A \cup B$ (read "A union B"), and the probability that a randomly selected person is American or has a brother is written $P(A \cup B)$.

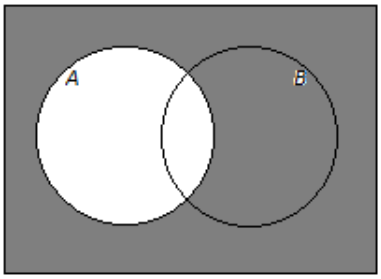

- The set of people who are not Americans is represented by the shaded region in the Venn diagram below.

This set is written A^C (read "A complement"), and the probability that a randomly selected person is not American is written $P(A^C)$.

© 2014 Common Core, Inc. Some rights reserved. commoncore.org
This work is licensed under a Creative Commons Attribution-NonCommercial-ShareAlike 3.0 Unported License.

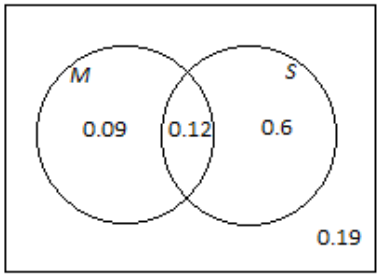

Now think about the cars available at a dealership. Suppose a car is selected at random from the cars at this dealership. Let the event that the car has manual transmission be denoted by M, and let the event that the car is a sedan be denoted by S. The Venn diagram below shows the probabilities associated with four of the regions of the diagram.

a. What is the value of $P(M \cap S)$?

0.12

b. Complete this sentence using and/or:

$P(M \cap S)$ is the probability that a randomly selected car has a manual transmission *and* is a sedan.

c. What is the value of $P(M \cup S)$?

$0.09 + 0.12 + 0.60 = 0.81$

d. Complete this sentence using and/or:

$P(M \cup S)$ is the probability that a randomly selected car has a manual transmission *or* is a sedan.

e. What is the value of $P(S^C)$?

$1 - (0.6 + 0.12) = 0.28$

f. Explain the meaning of $P(S^C)$.

$P(S^C)$ is the probability that a randomly selected car is not a sedan.

© 2014 Common Core, Inc. Some rights reserved. commoncore.org
This work is licensed under a Creative Commons Attribution-NonCommercial-ShareAlike 3.0 Unported License.